MATHEMATICS WORKSHEET

SESSION 2024-25

Name: _____ Class/ Sec: PPII _____ Date: _____

What comes after? Fill in the missing numbers.

18		19	
7		11	
12		13	
16		5	

Write the numbers that comes in between the numbers given.

1) 11 ___ 13

2) 5 ___ 7

3) 2 ___ 4

4) 15 ___ 17

5) 18 ___ 20

6) 7 ___ 9